Summer Time Word Problems

I had 10 strawberries for lunch at the picnic. My friend gave me 4 more. How many did I have altogether?

Circle the right sign:

+ -

Show it on the tens frame:

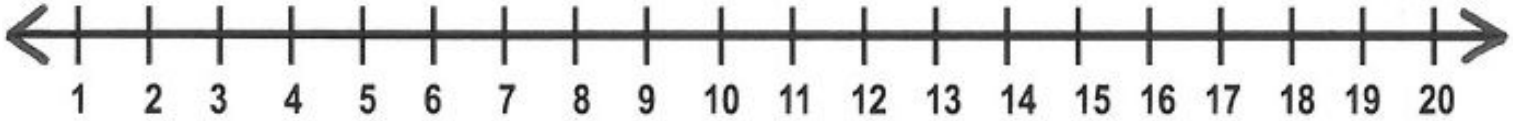

Show it on the number line:

What is the answer?

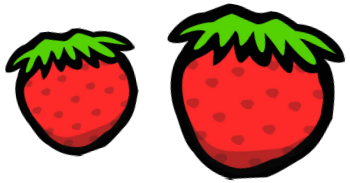

Fill in the equation:

_____ ☐ _____ = _____

@Jordan_priestle

Summer Time Word Problems

I had 16 strawberries as a snack at the picnic. I ate 5. How many strawberries do I have left?

Circle the right sign:

+ -

Show it on the tens frame:

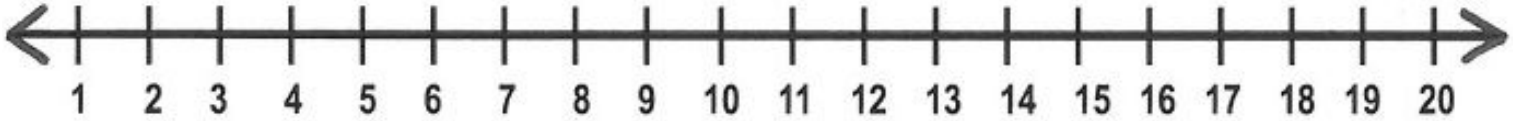

Show it on the number line:

What is the answer?

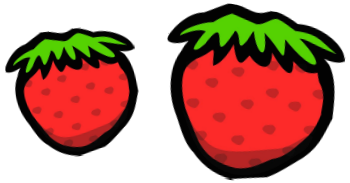

Fill in the equation:

_____ ☐ _____ = _____

@Jordan_priestle

Summer Time Word Problems

I had 6 pieces of watermelon for lunch. I got hungry and had another 8 pieces. How many did I eat altogether?

Circle the right sign:

+ -

Show it on the tens frame:

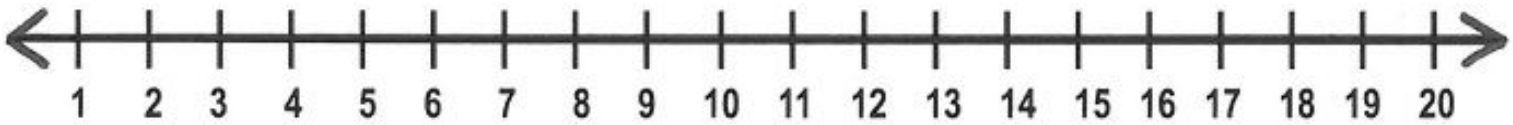

Show it on the number line:

What is the answer?

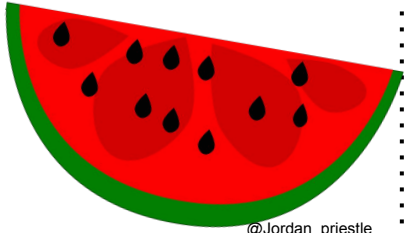

Fill in the equation:

_____ ☐ _____ = _____

@Jordan_priestle

Summer Time Word Problems

I had 15 pieces of watermelon for lunch at the picnic. I got hungry and ate 8 pieces. How many pieces of watermelon are left?

Circle the right sign:

+ -

Show it on the tens frame:

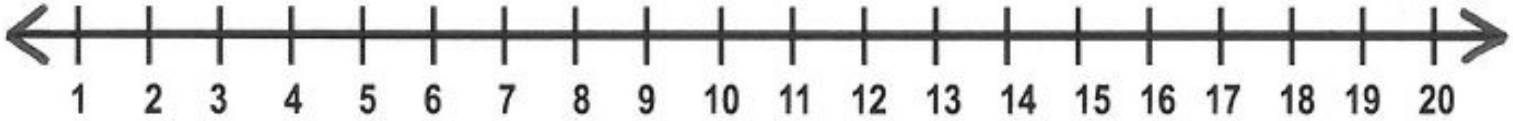

Show it on the number line:

What is the answer?

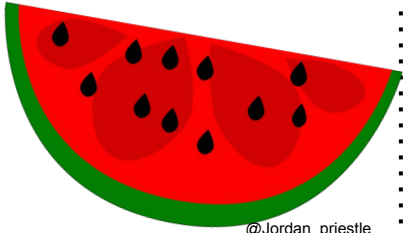

Fill in the equation:

_____ ☐ _____ = _____

@Jordan_priestle